Open Number Line Addition Worksheet

Directions: Solve each problem by using the number line to the right.

12 + 36 = ☐	
8 + 45 = ☐	
29 + 22 = ☐	
41 + 27 = ☐	
52 + 13 = ☐	
68 + 13 = ☐	
37 + 53 = ☐	
83 + 9 = ☐	
24 + 35 = ☐	
78 + 15 = ☐	