COUNTING NUMBERS

Count the number of objects and write it on the line.

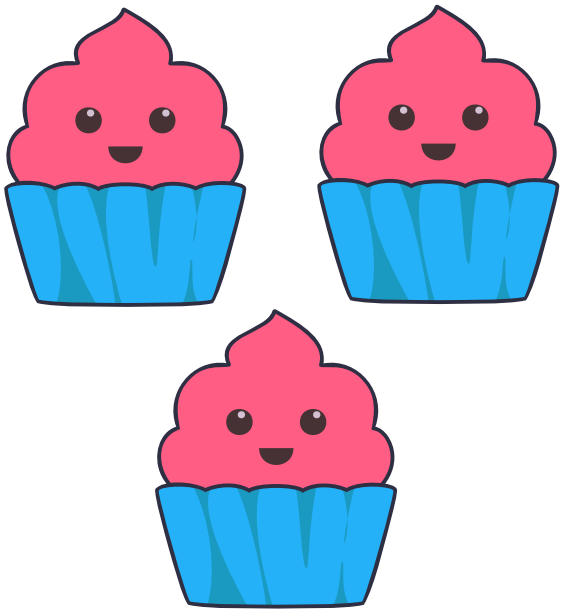

How many ____?

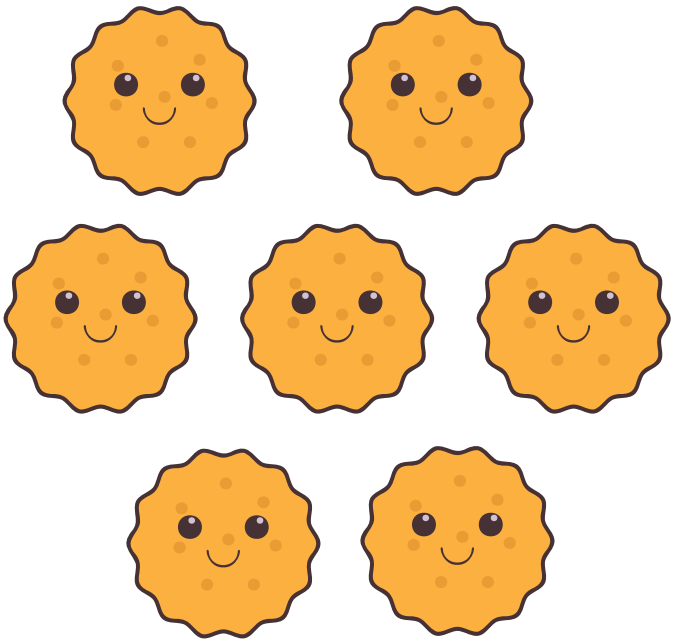

How many ____?

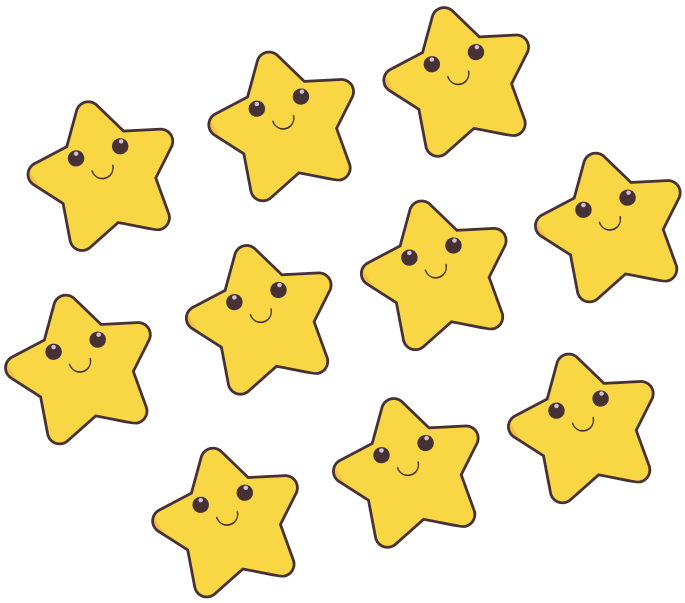

How many ____?

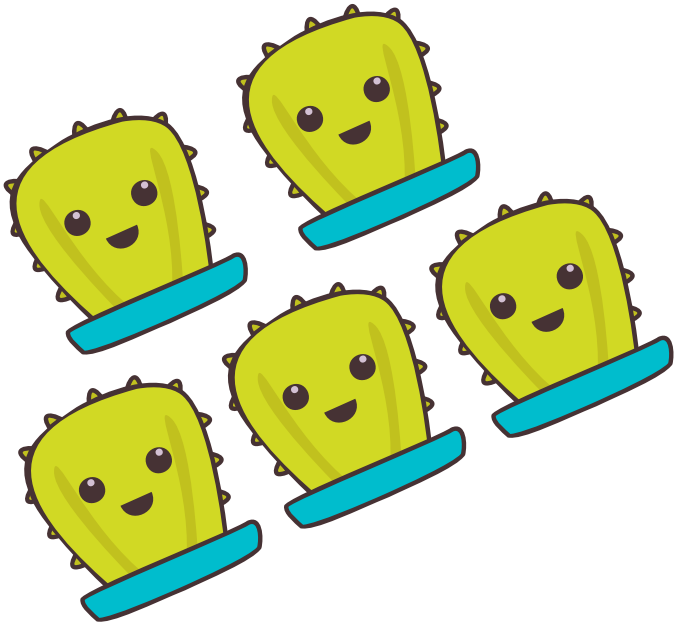

How many ____?

COUNTING NUMBERS

Count the number of objects and write it on the line.

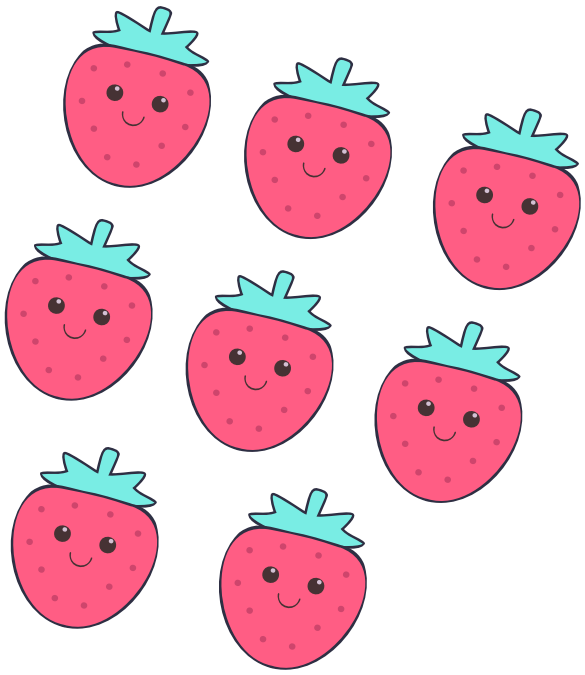

How many ____?

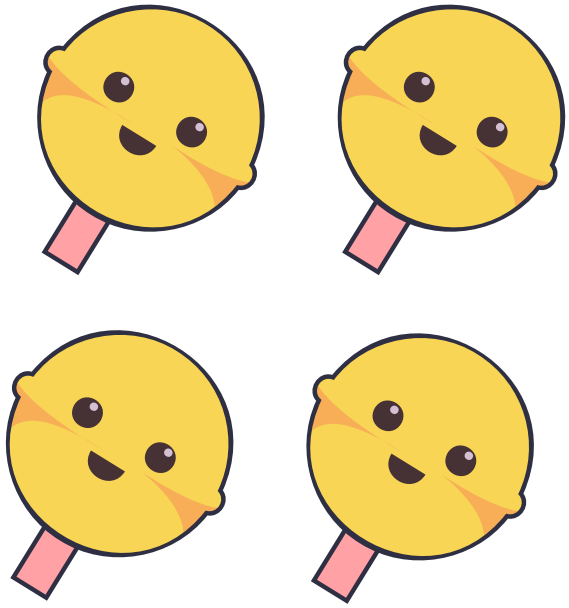

How many ____?

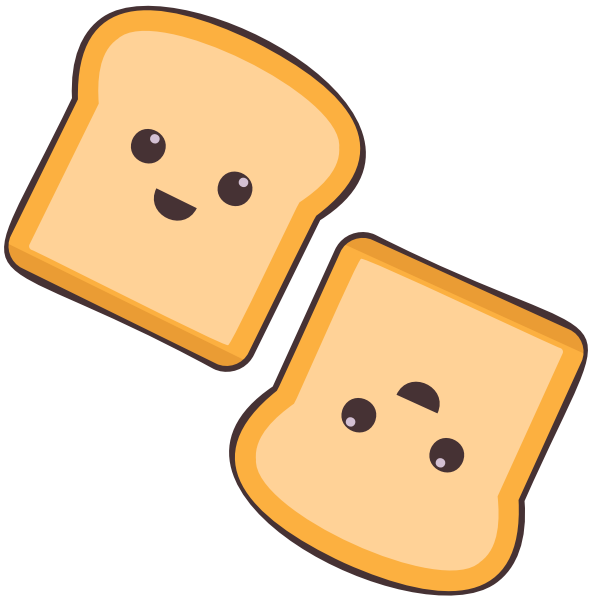

How many ____?

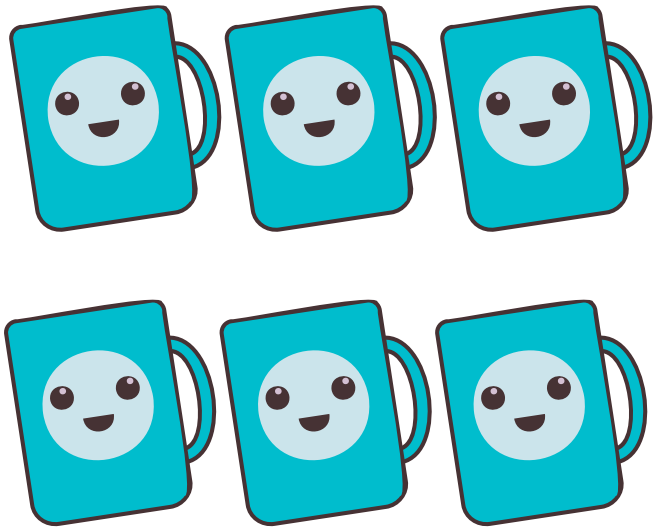

How many ____?

COUNTING NUMBERS

Count the number of objects and write it on the line.

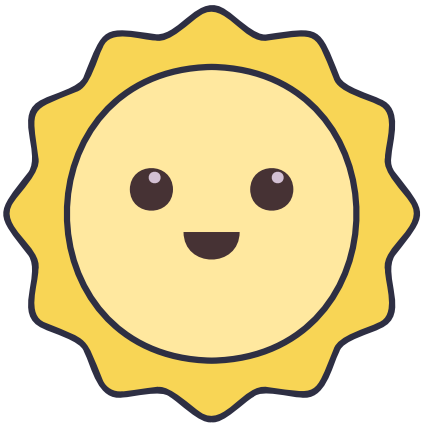

How many ____?

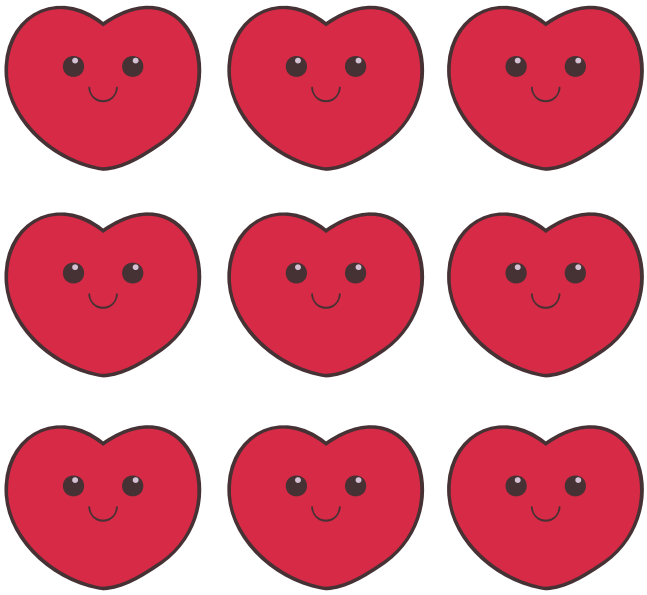

How many ____?